STRETCHES

TEXT: 5.2

LAST NAME	FIRST NAME	DATE

1 (3 points)**.** Graph one full period of the function

$$y(x) = \sin(x/2)$$

Identify coordinates of 5 points within that period by placing them on grid intersections.

Period: Amplitude:

2 (3 points)**.** Graph one full period of the function

$$y(x) = -4\cos(x)$$

Identify coordinates of 5 points within that period by placing them on grid intersections.

Period: Amplitude: Reflection(s)?

3

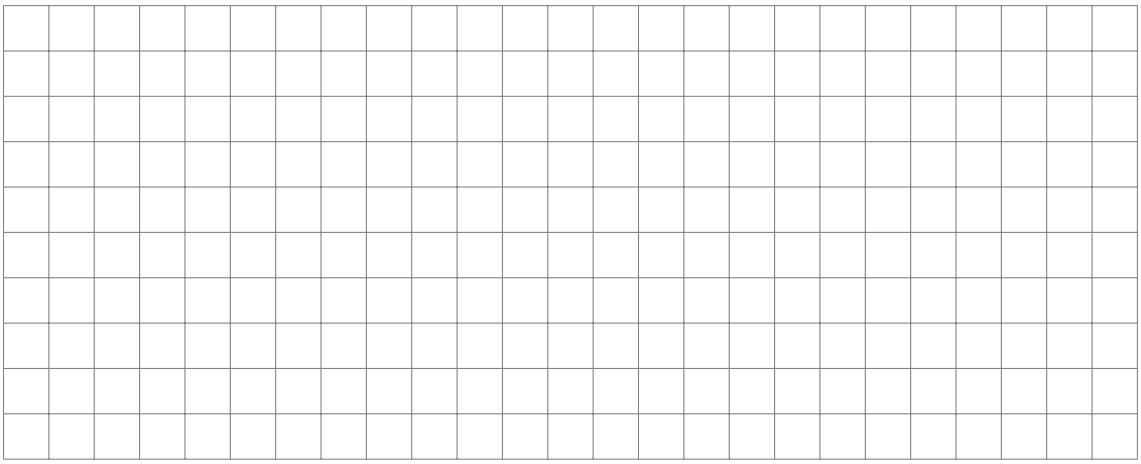

(3 points)**.** Graph one full period of the function

$$y(x) = \tan(3x)$$

Identify coordinates of 3 points within that period by placing them on grid intersections.

Period: Vertical Stretch:

4

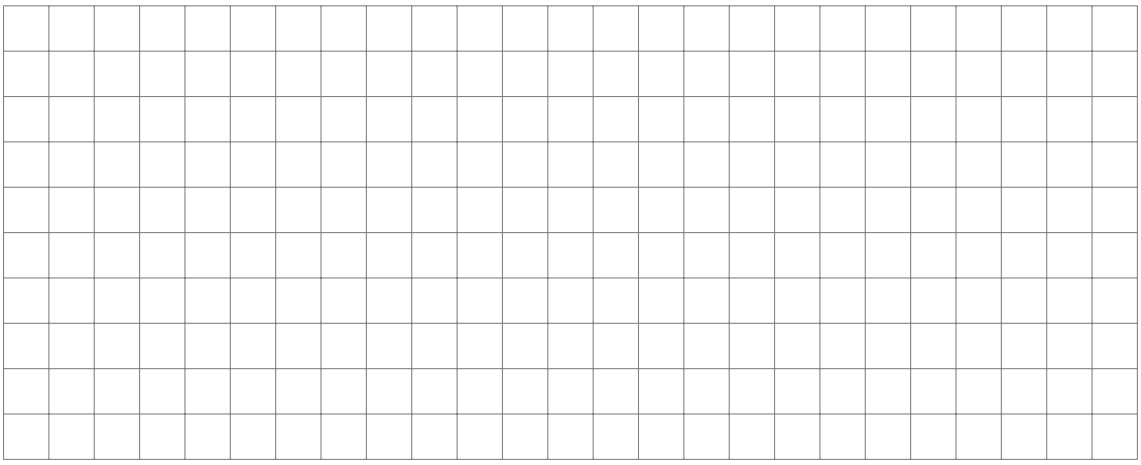

(3 points)**.** Graph one full period of the function

$$y(x) = \frac{1}{3}\sin(2x)$$

Identify coordinates of 5 points within that period by placing them on grid intersections.

Period: Amplitude:

5

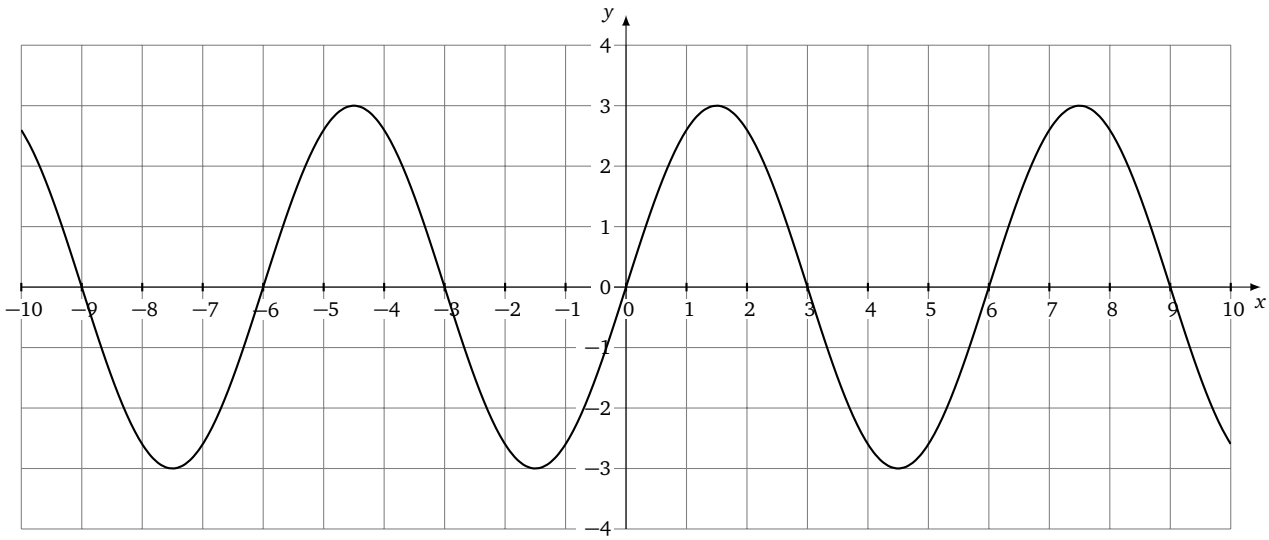

(4 points)**.** Find an expression for the shown function.

Period: Amplitude: Expression:

6

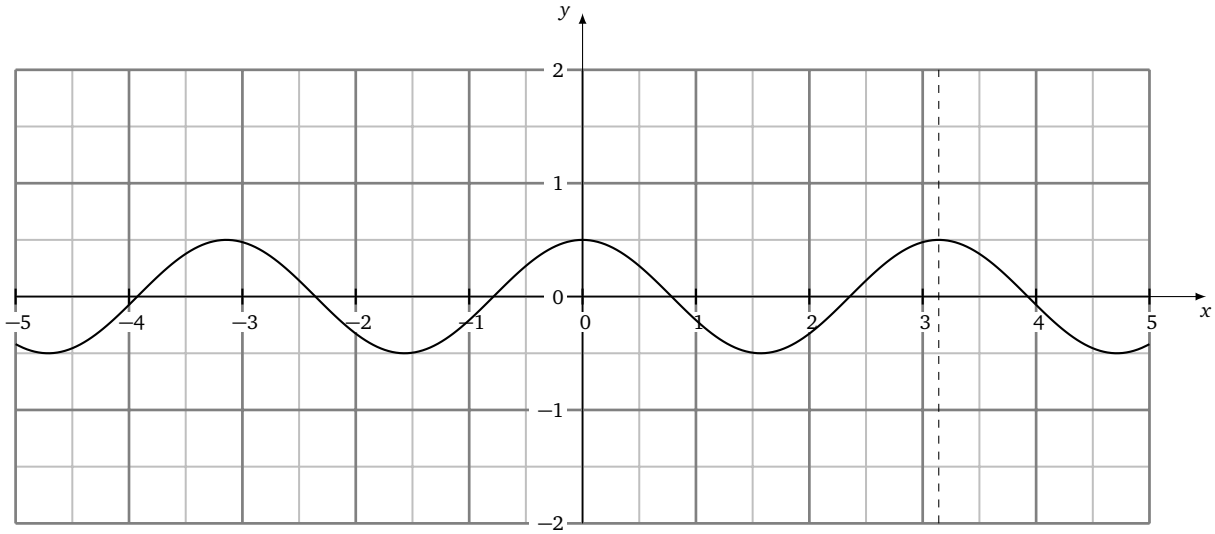

(4 points)**.** Find an expression for the shown function.

Period: Amplitude: Expression:

7 (3 points)**.** Graph one full period of the function

$$y(x) = 10\tan(-\pi x)$$

Identify coordinates of 3 points within that period by placing them on grid intersections.

Period: Vertical Stretch: Reflection(s)?

8 (3 points)**.** Graph one full period of the function

$$y(x) = 5\cos\left(\frac{\pi}{4}x\right)$$

Identify coordinates of 5 points within that period by placing them on grid intersections.

Period: Amplitude:

CC-BY-SA